NAME _____ DATE _____

ADDITION SENTENCES

Write an expression that in the given groups the number of objects are equal or not, if so write an equal sign between the groups.

Example:

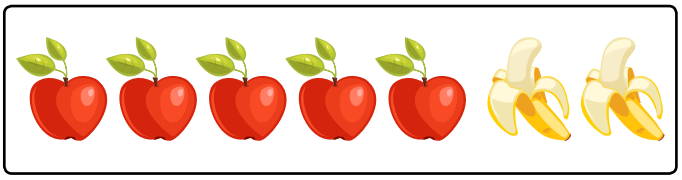

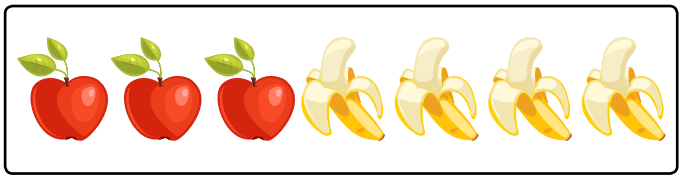

5 + 2 ○ 3 + 4

1)

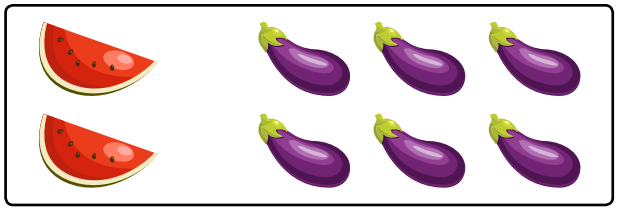

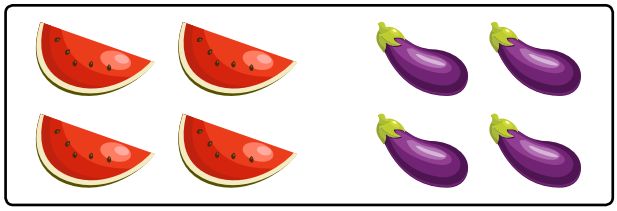

☐ + 6 ○ ☐ + 4

2)

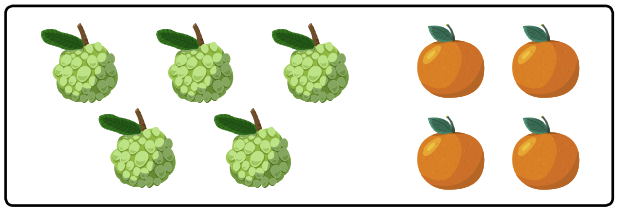

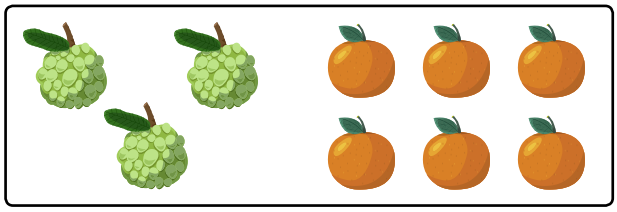

5 + ☐ ○ 3 + ☐

3)

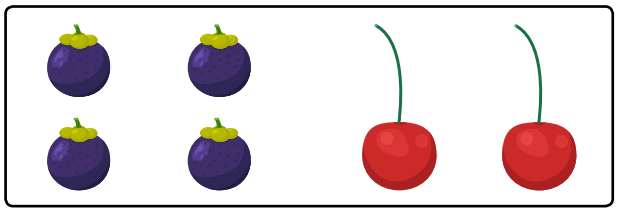

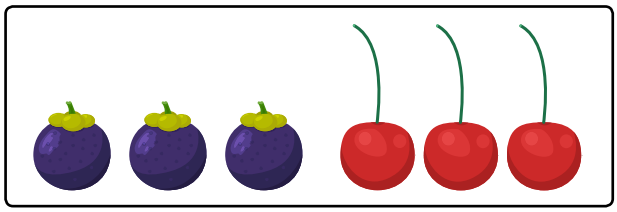

☐ + 2 ○ 3 + ☐

edubuzzkids.com © 2013. All Rights Reserved.